Name: _____

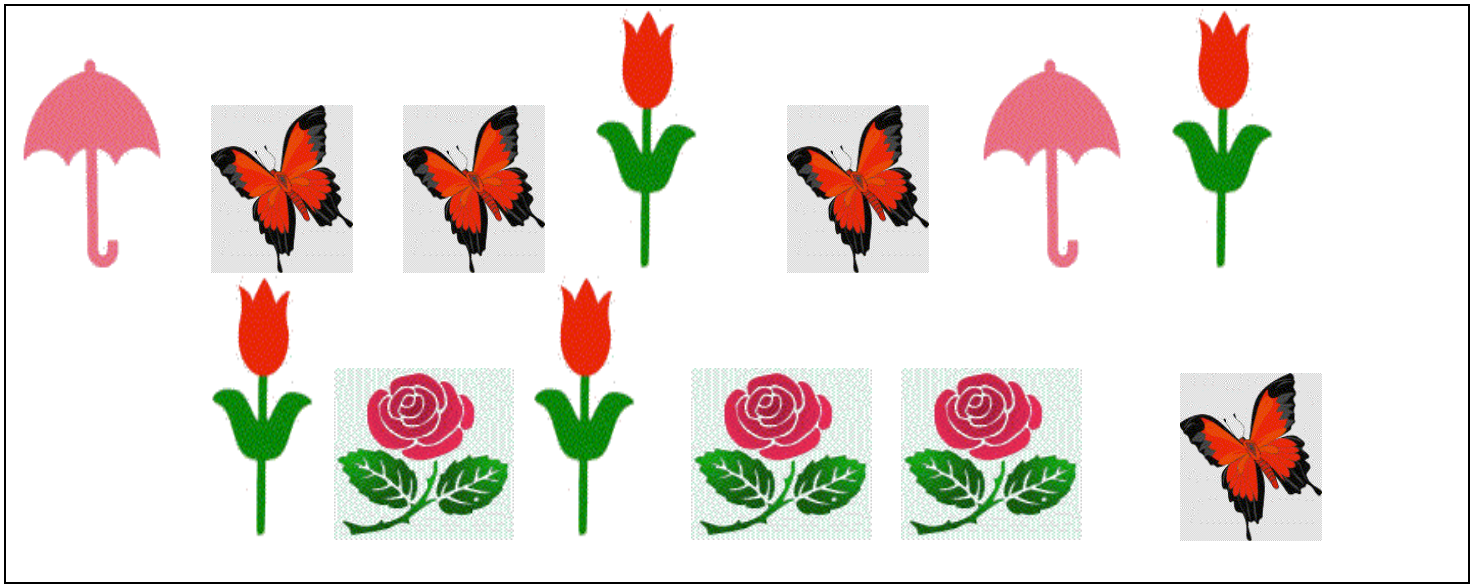

Count how many there are of each kind. Graph that number by coloring in the correct number of boxes above each one.

5				
4				
3				
2				
1				
	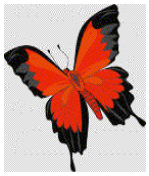	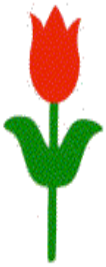	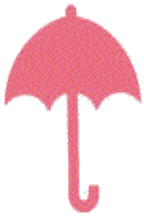	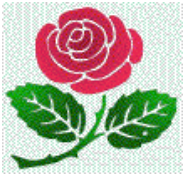

Name: _____

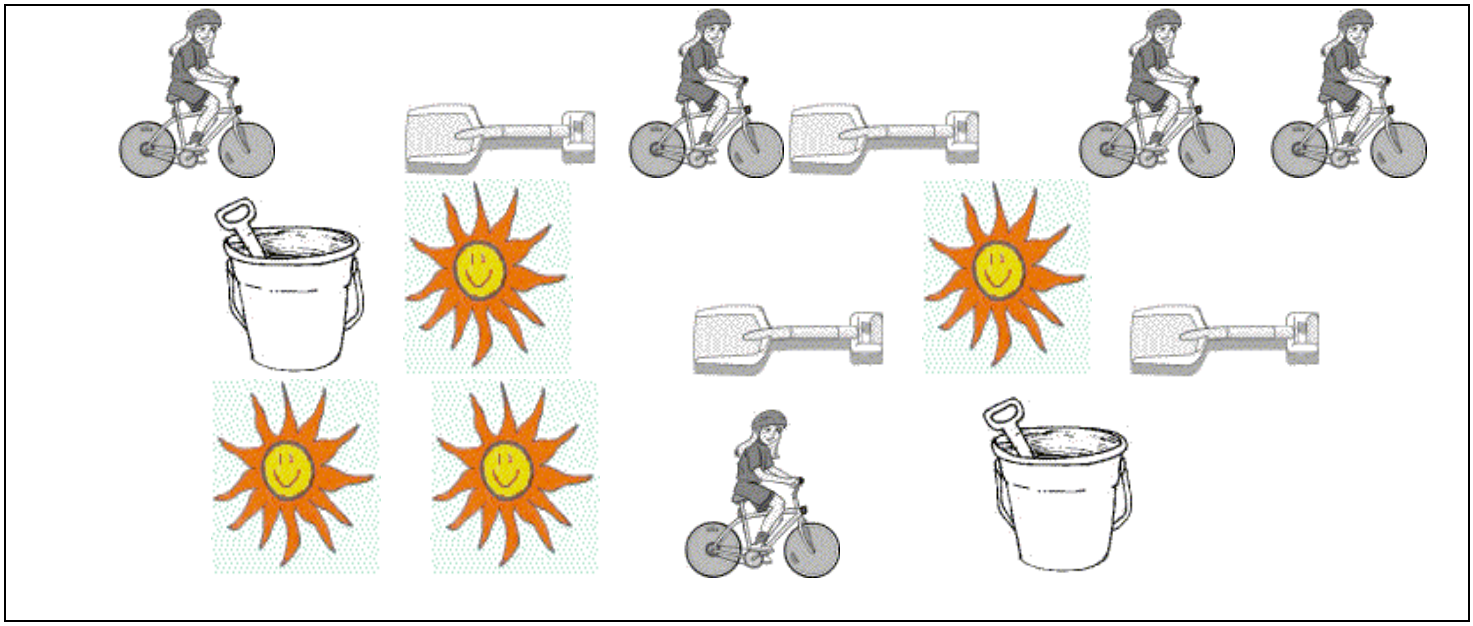

Count how many there are of each kind. Graph that number by coloring in the correct number of boxes above each one.

5				
4				
3				
2				
1				
	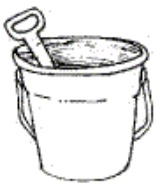	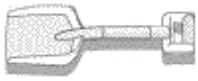	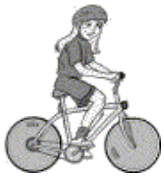	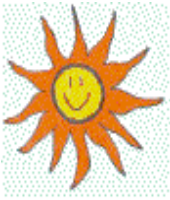