Number of Sweethearts Name: _____

					8
					7
					6
					5
					4
					3
					2
					1
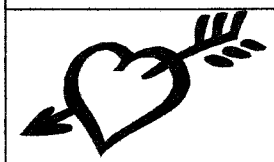 purple	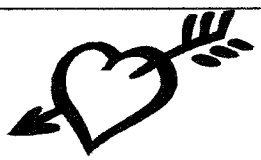 orange	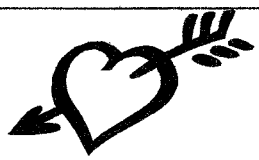 green	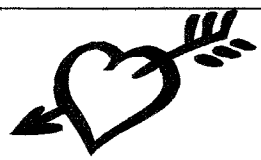 white	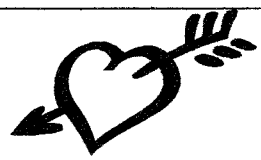 yellow	

Sort and graph all your Sweetheart candies.

Susan Craig – JFK School, Milford, CT